Berried in Books

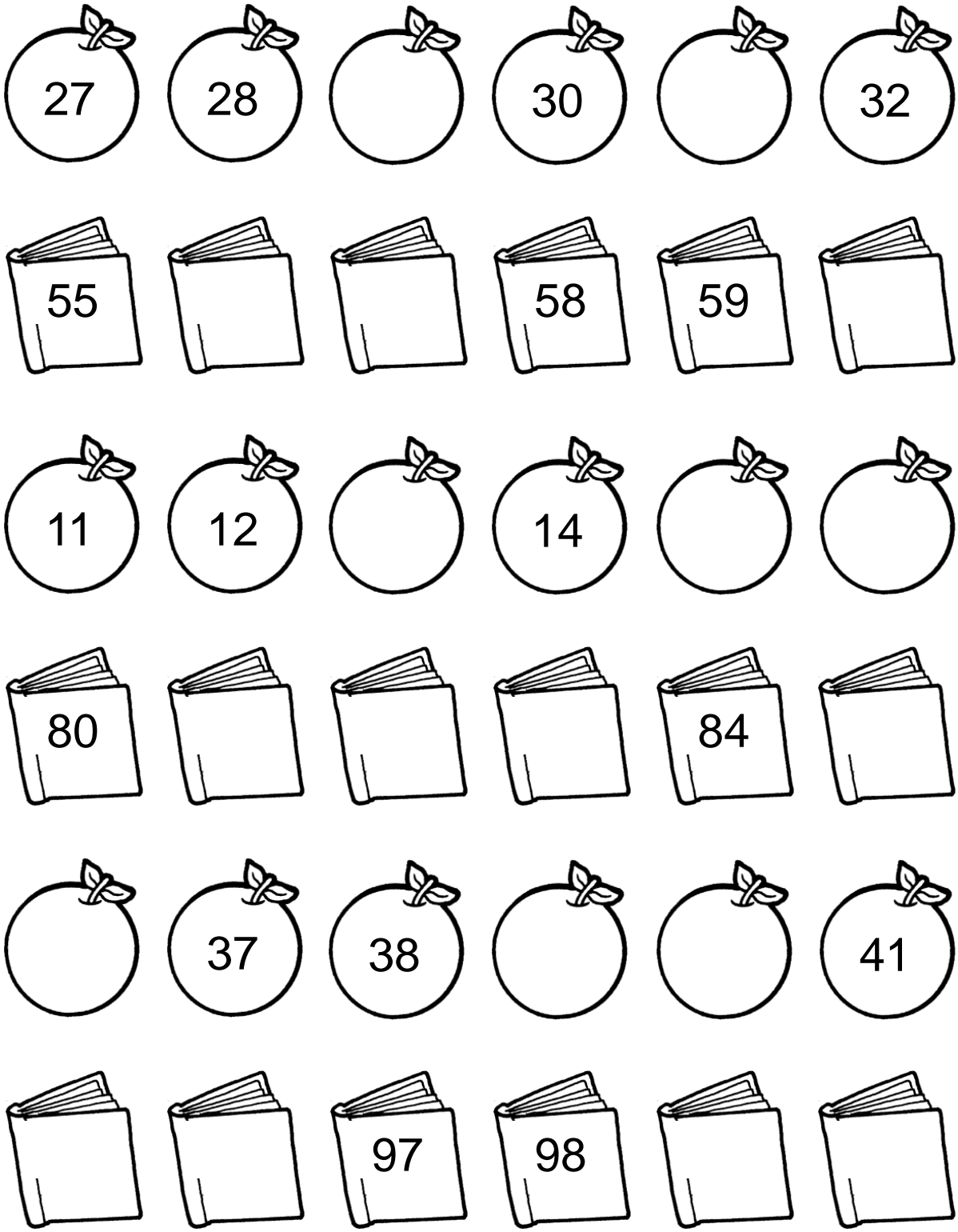

Write the missing numbers.

Duck, Duck, Goose

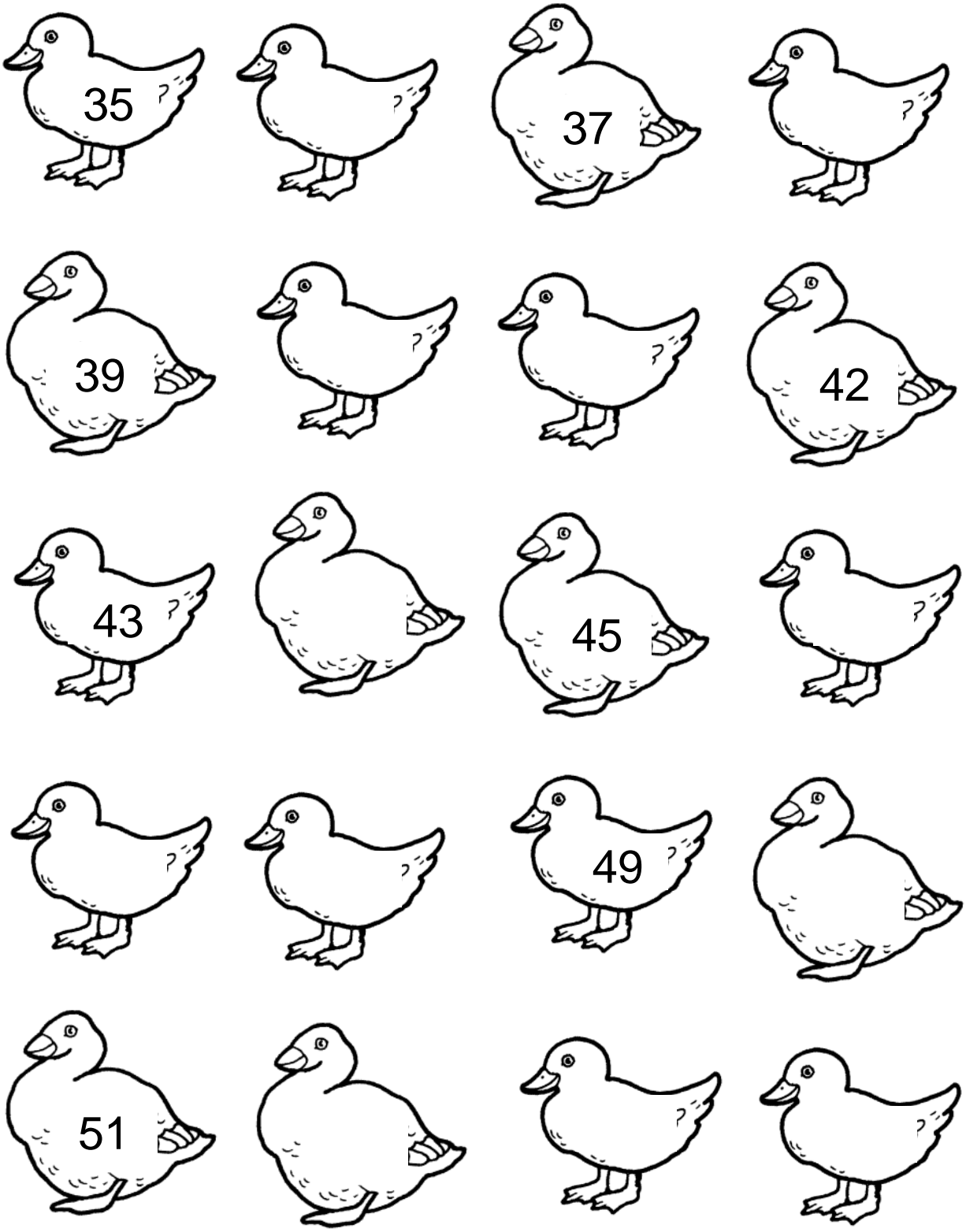

Write the missing numbers.

Help the Homeless

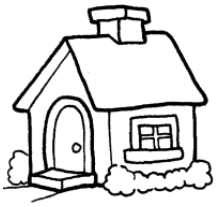

Who lives in each home? A living thing is inside each tent. Draw a line to its new home.

11 - 30

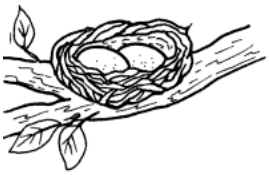

31 - 50

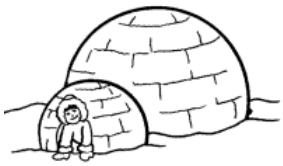

51 - 70

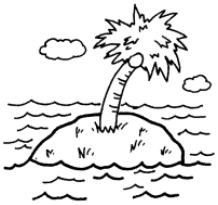

71 - 90

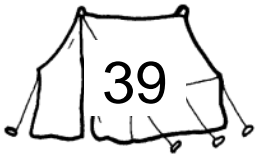

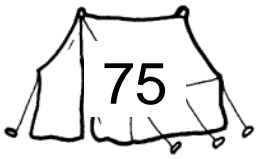

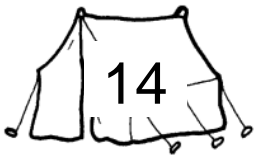

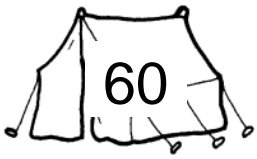

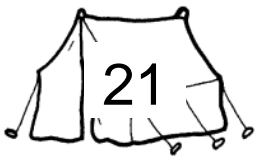

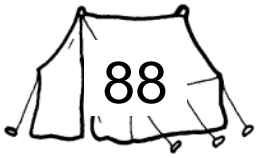

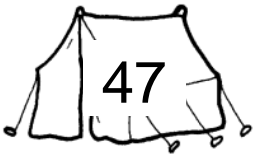

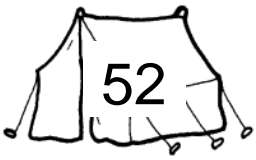

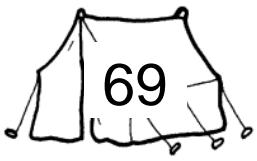

Nuts for Numbers

Write the missing numbers.

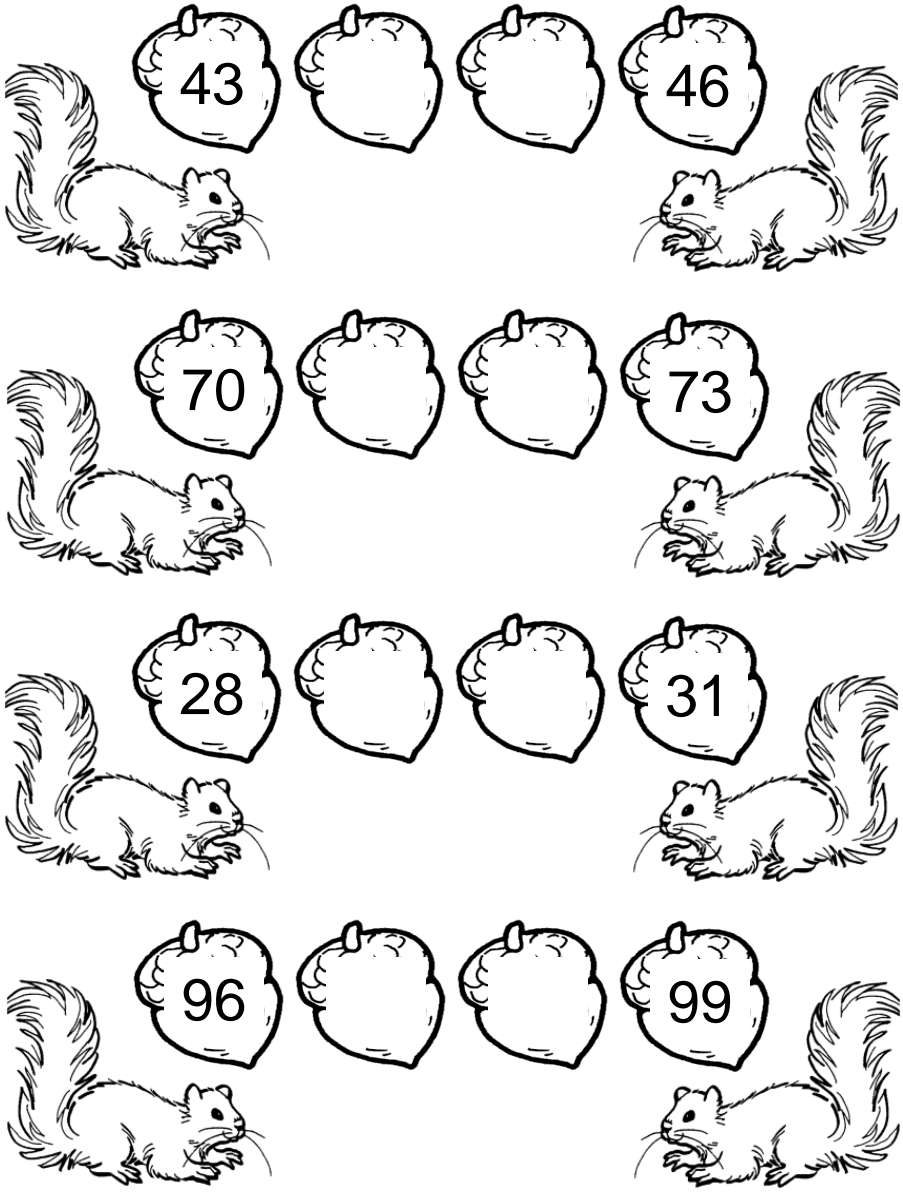

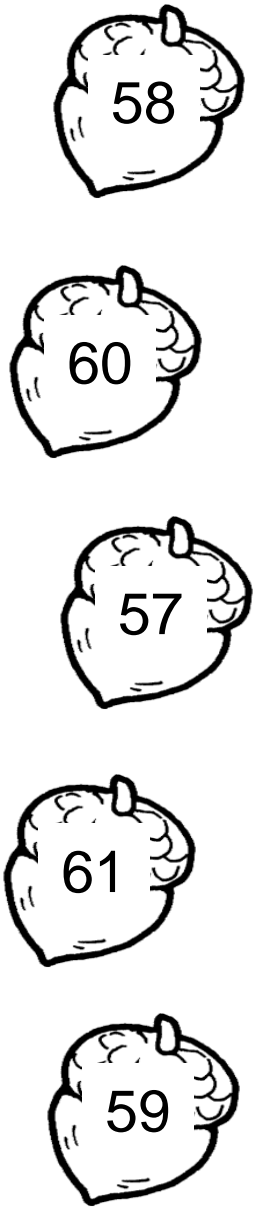

Put the big acorns in order from the smallest number to the largest number.

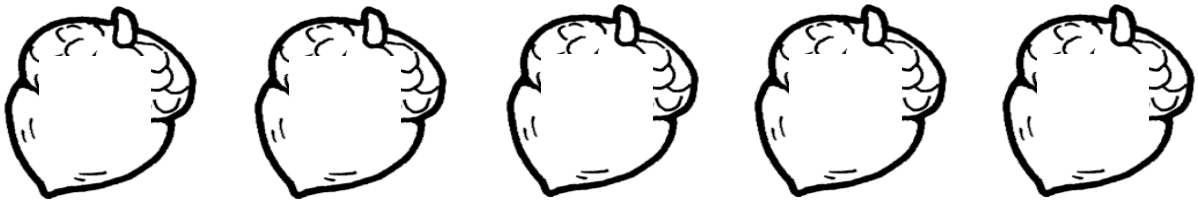

Out on a Limb

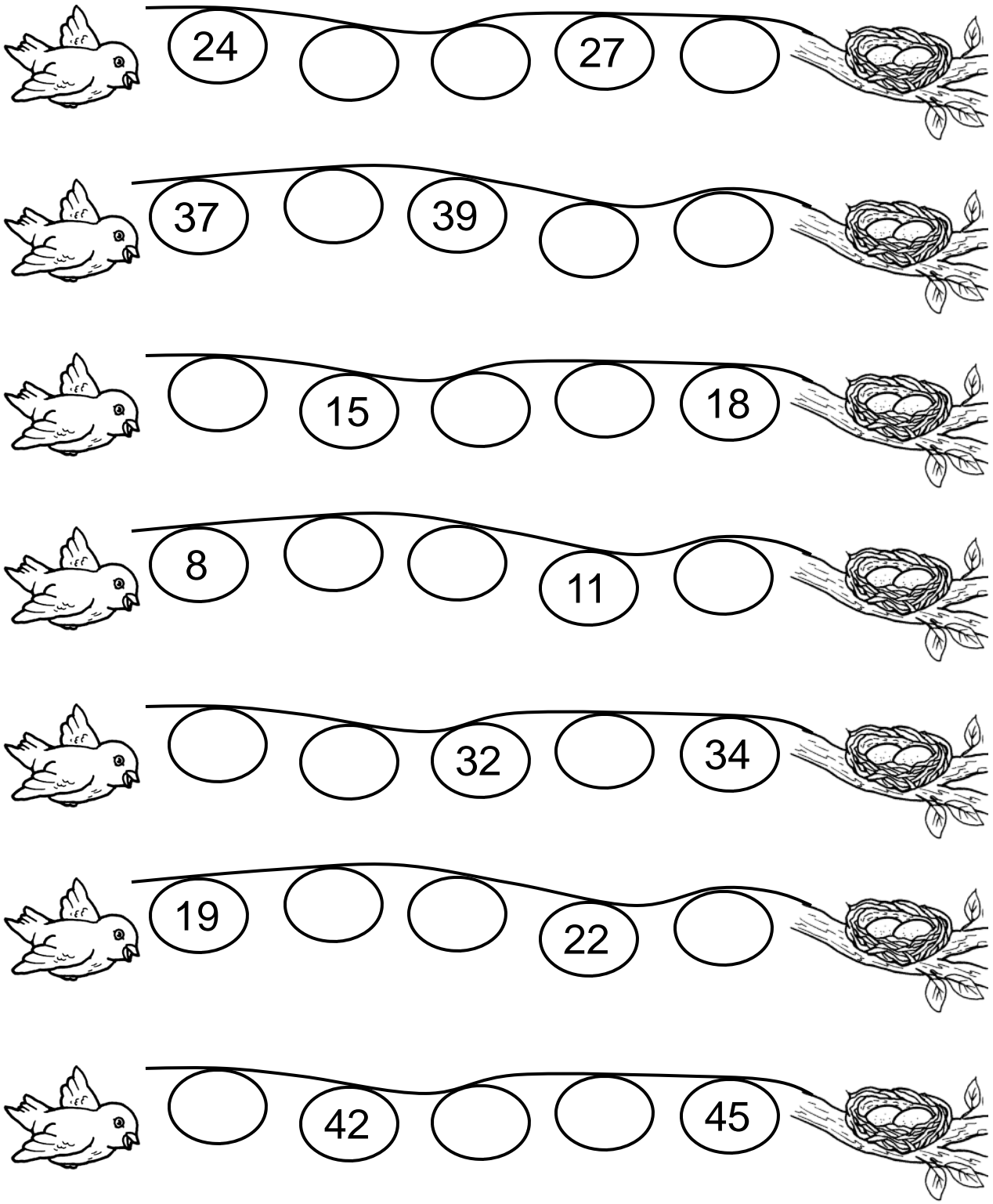

Help each bird get to its nest by filling in the missing numbers.

Ants Go Marching

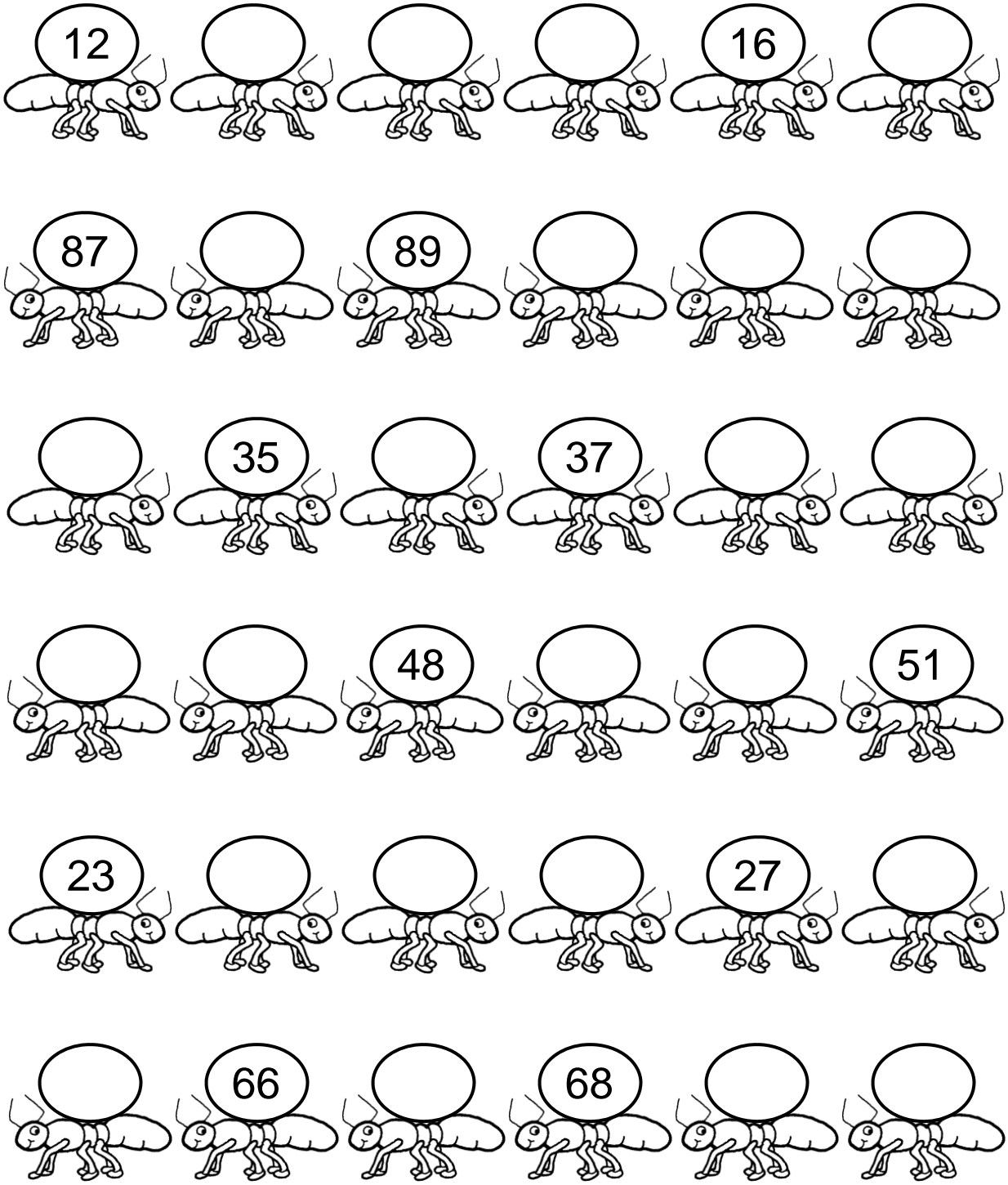

Write the missing numbers.

At the Pond

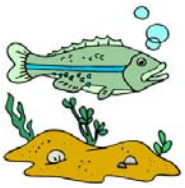

Help each animal get their eggs in order. Write the numbers from least to greatest.

18 ( ) ( ) ( ) ( )

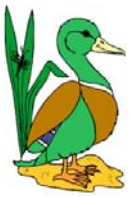

37 ~~18~~ 51 44 29

( ) ( ) ( ) ( ) ( )

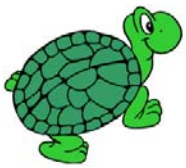

13 56 19 65 47

( ) ( ) ( ) ( ) ( )

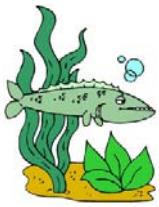

92 28 74 49 20

( ) ( ) ( ) ( ) ( )

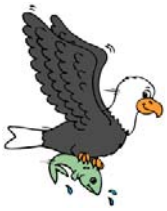

66 59 63 50 61

( ) ( ) ( ) ( ) ( )

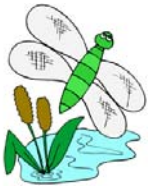

40 21 36 29 46

( ) ( ) ( ) ( ) ( )

75 50 25 100 10

Critter Order

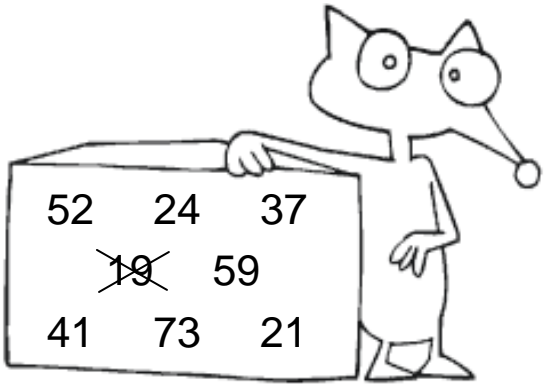

Write each critter's numbers in order from least to greatest.

19 least			
			greatest

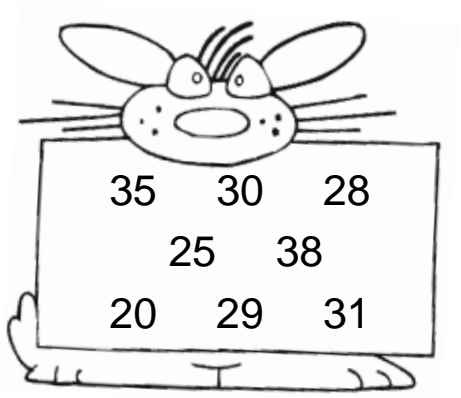

least			
			greatest

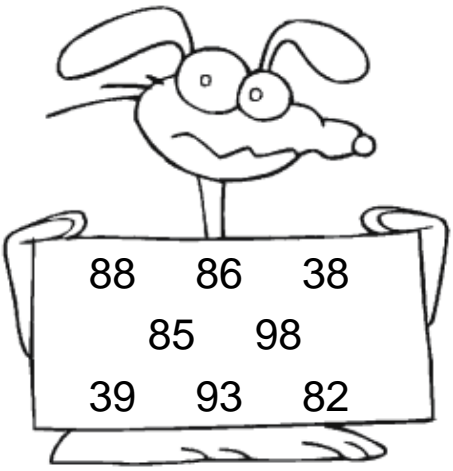

least			
			greatest

Number Crazy

In each row of crazy puppets, circle the greatest number and underline the least.

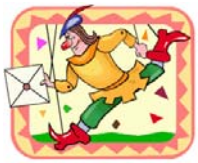
34

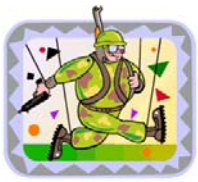
31

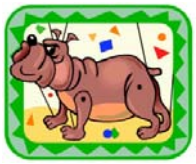
23

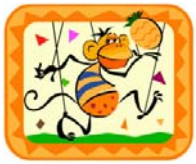
32

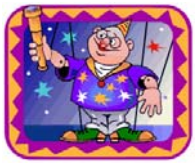
13

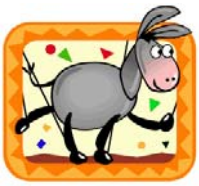
62

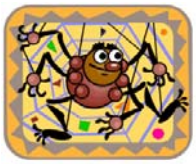
68

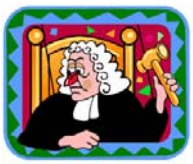
55

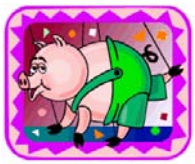
59

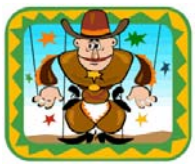
70

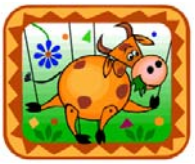
87

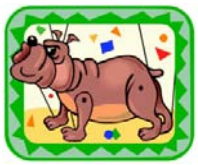
91

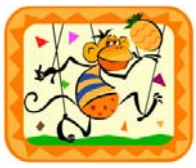
79

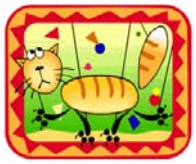
75

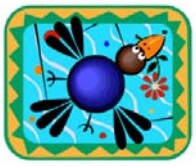
83

Write any number that is LESS than the number given.

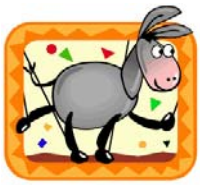
54 > ☐

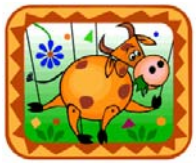
31 > ☐

Write any number that is GREATER than the number given.

☐ > 18
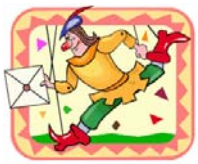

☐ > 75
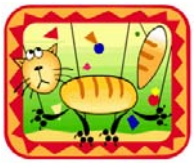

Now and Later

Write ANY three numbers that come **between** the two numbers given.

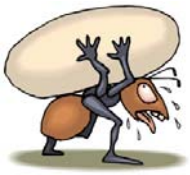

21				35

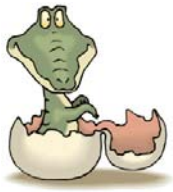

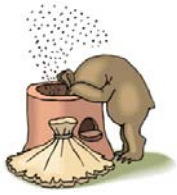

8				14

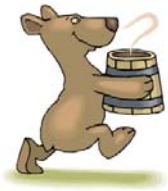

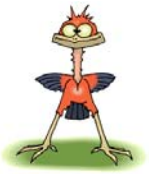

68				79

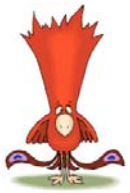

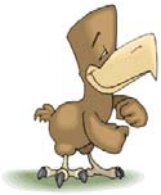

55				67

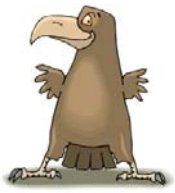

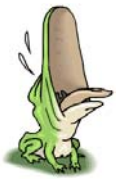

82				93

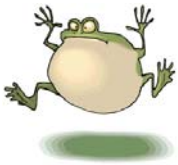

least			
			greatest

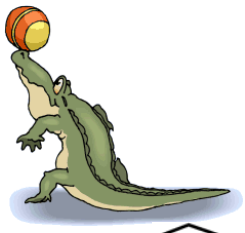

Put these numbers in order.

43 38 27

30 41

34 20 29

Numbers In Their Places

Write each number from the boxes below into the best box in the rows above.

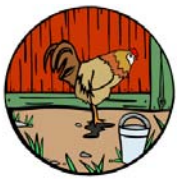

36				40

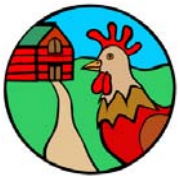

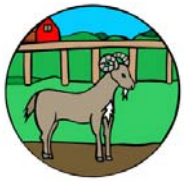

17				21

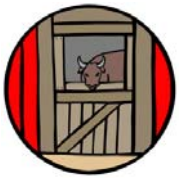

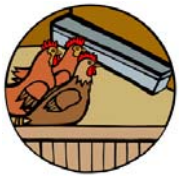

31				35

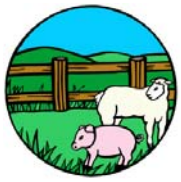

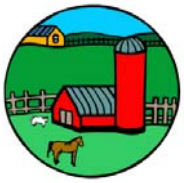

88				92

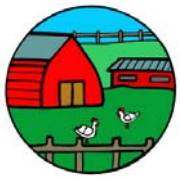

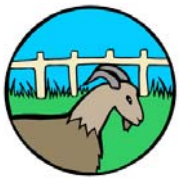

49				53

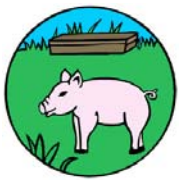

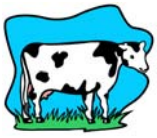

51	32	18	91	37	52	34	20
89	38	50	33	19	39	90	

Counting Sheep

Circle the number that comes **between** the other two numbers.

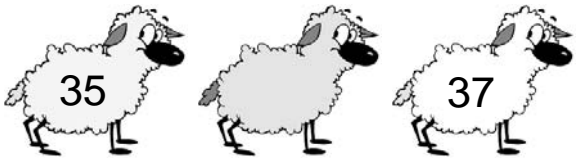

33 39 36 34

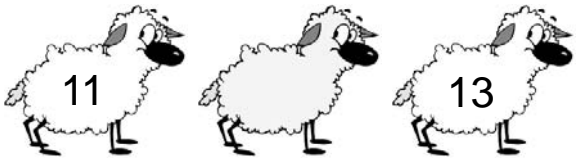

9 12 15 10

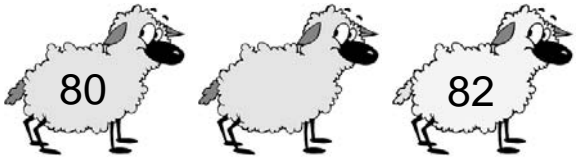

81 79 78 83

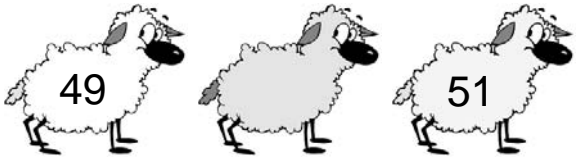

48 52 47 50

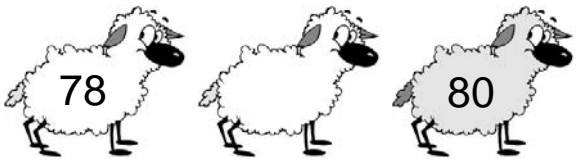

76 79 81 77

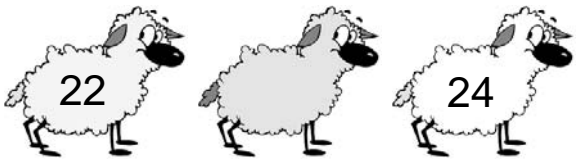

23 21 33 32

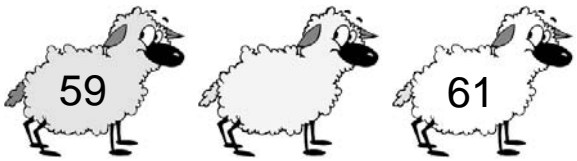

58 60 62 70

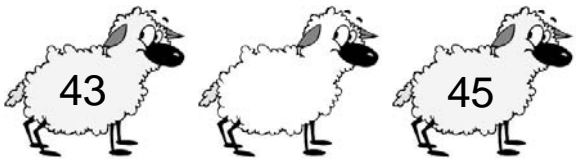

53 54 44 34